Exercise – DAC / AC Lookahead

- 8-

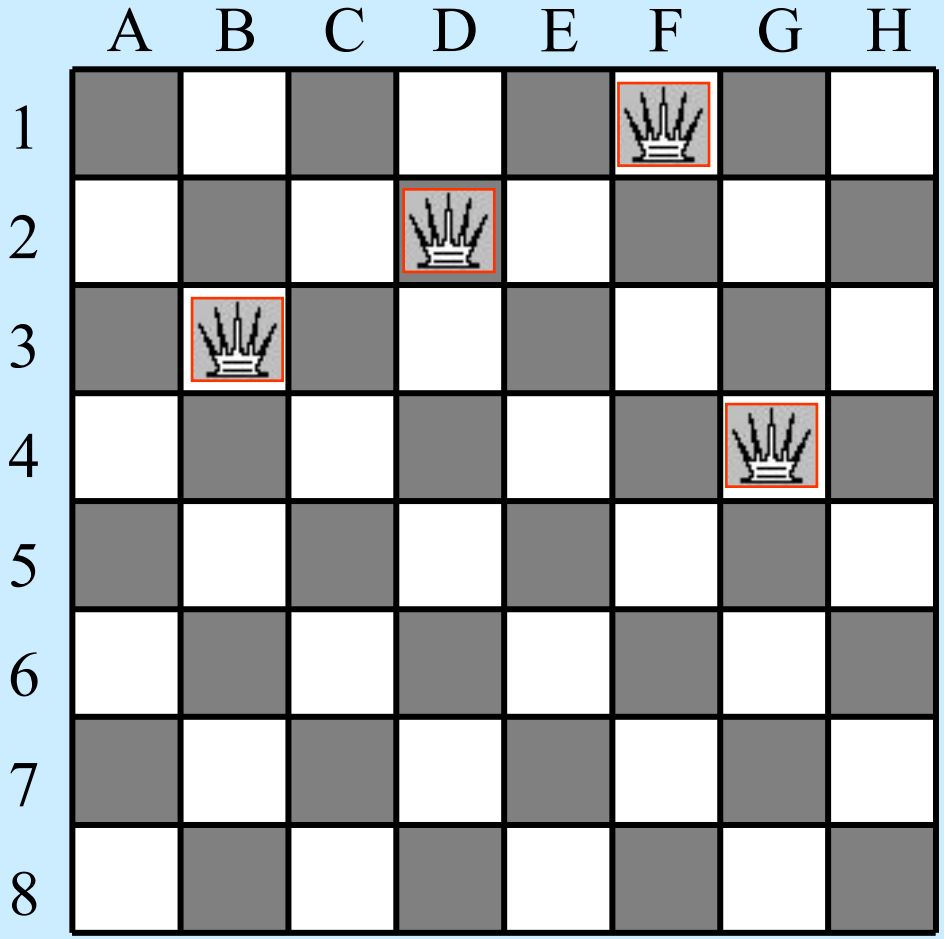

Queens Problem
- Four queens have been placed
- What's the effect of maintaining
  - DAC ?
  - AC?
- Where should one label next?